Quiz #3: Monday, Oct 3

Name: _____ Recitation R02 (M)

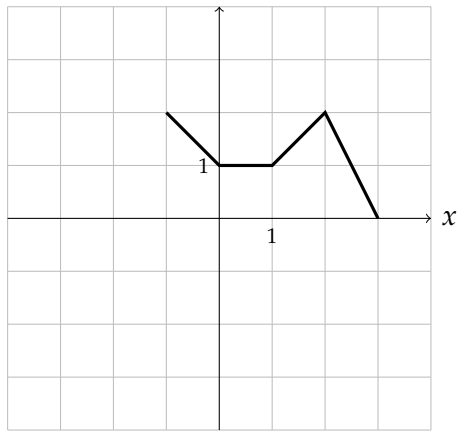

Below is the graph of a function $p(x)$.

$y = p(x)$

Sketch graphs of the following functions on the axes provided:

(a)

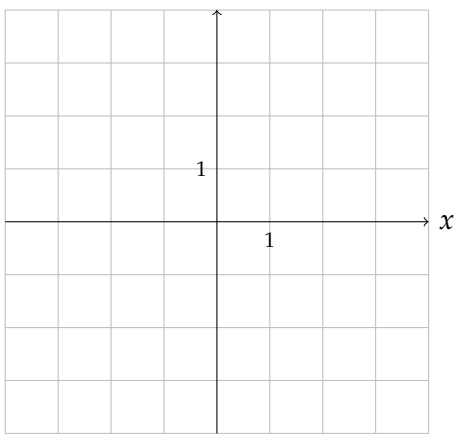

$y = p(x+3)$

(b)

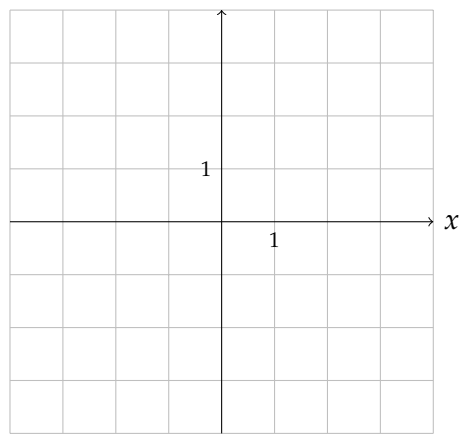

$y = -2p(x+3)$

Quiz #3: Monday, Oct 3

Name: _____ Recitation R02 (M)

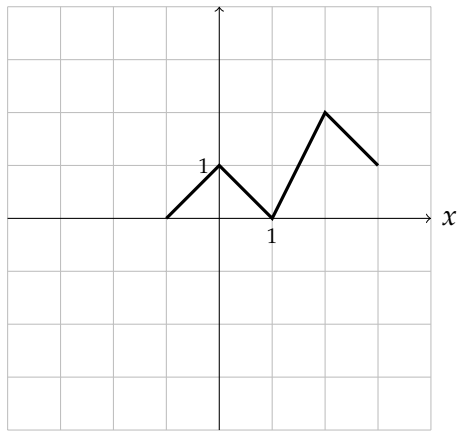

Below is the graph of a function $q(x)$.

$y = q(x)$

Sketch graphs of the following functions on the axes provided:

(a)

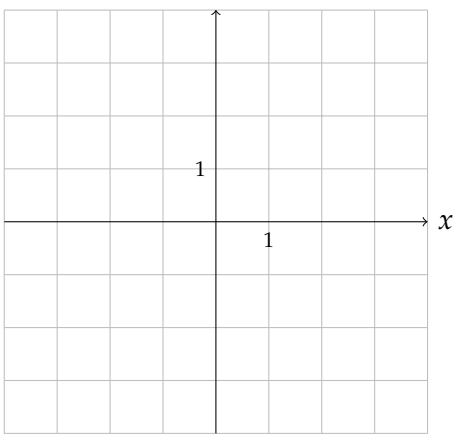

$y = q(-x)$

(b)

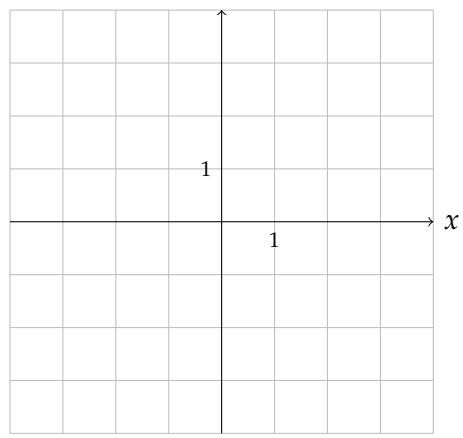

$y = 2q(-x) - 1$

Quiz #3: Tuesday, Oct 4

Name: _____ Recitation R04 (Tu)

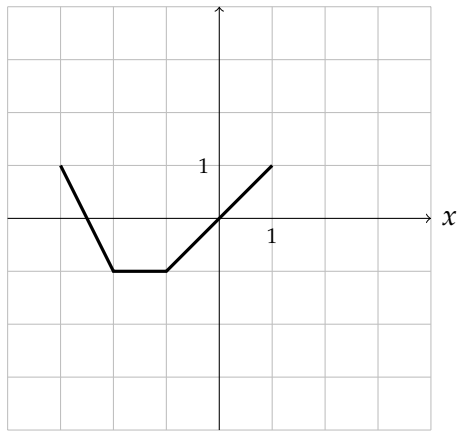

Below is the graph of a function $q(x)$.

$y = q(x)$

Sketch graphs of the following functions on the axes provided:

(a)

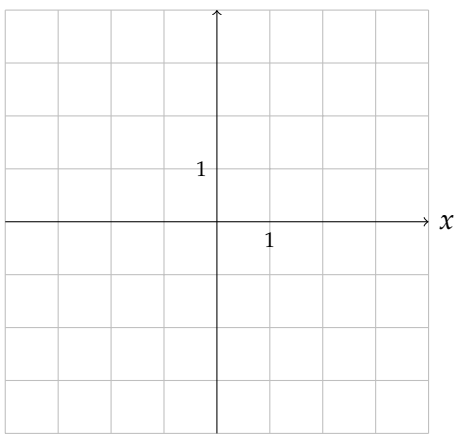

$y = q(x-2)$

(b)

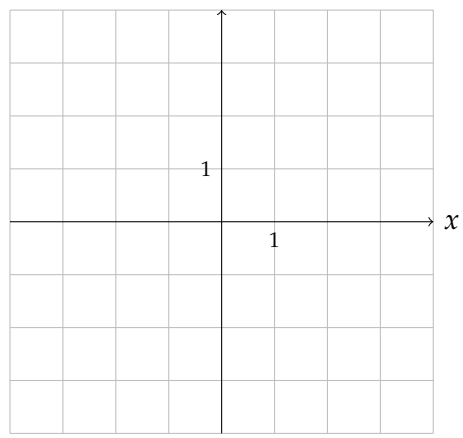

$y = -3q(x-2)$

Quiz #3: Tuesday, Oct 4

Name: _____ Recitation R04 (Tu)

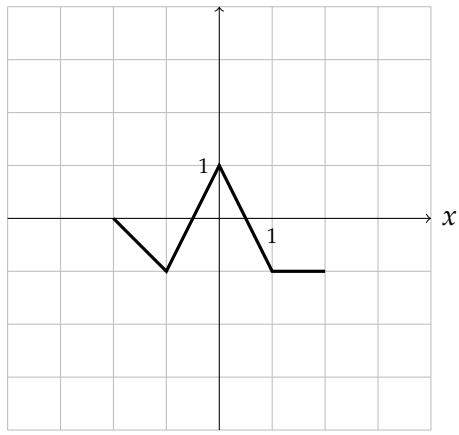

Below is the graph of a function $w(x)$.

$y = w(x)$

Sketch graphs of the following functions on the axes provided:

(a)

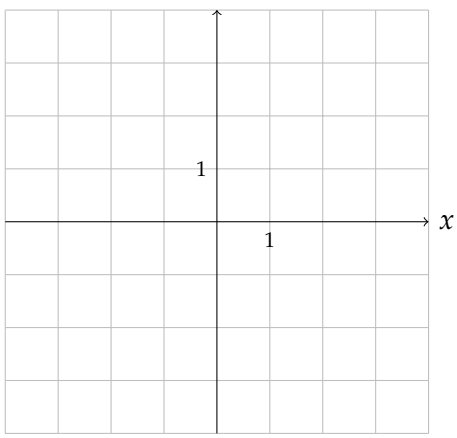

$y = w(-x)$

(b)

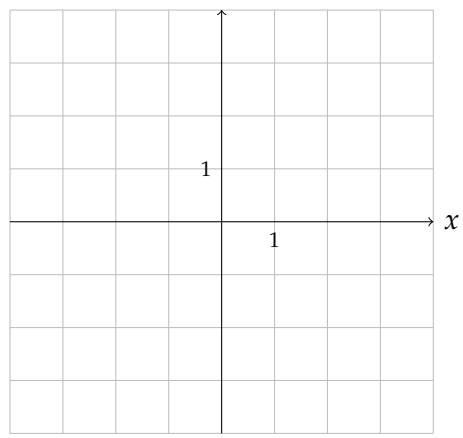

$y = 2w(-x) + 1$

Quiz #3: Wednesday, Oct 5

Name: _____ Recitation R03 (W)

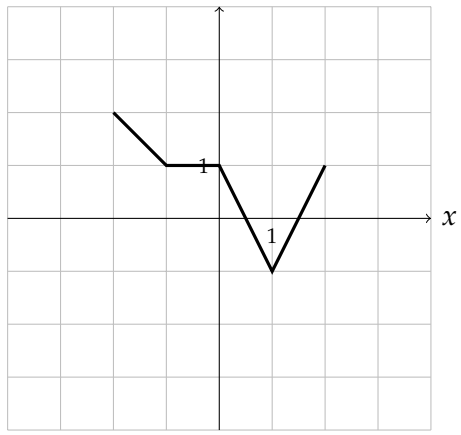

Below is the graph of a function $j(x)$.

$y = j(x)$

Sketch graphs of the following functions on the axes provided:

(a)

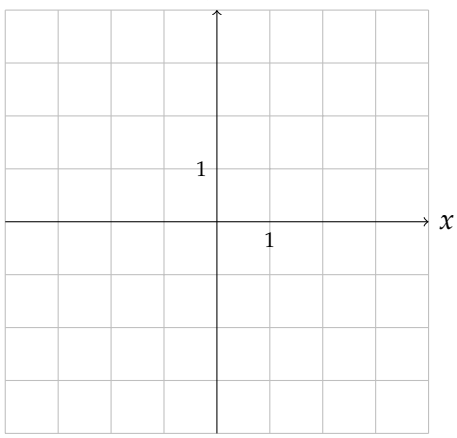

$y = j(-x)$

(b)

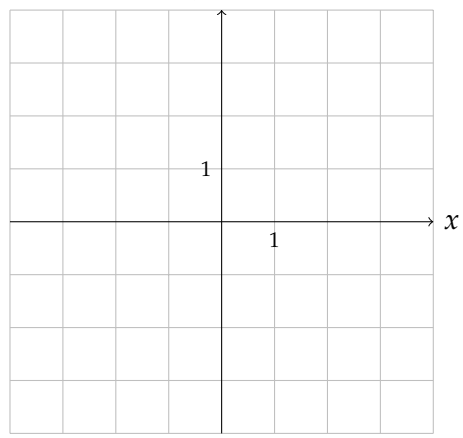

$y = 2j(-x) - 1$

Quiz #3: Wednesday, Oct 5

Name: _____ Recitation R03 (W)

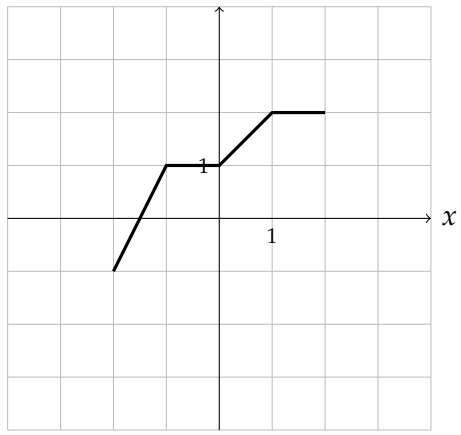

Below is the graph of a function $q(x)$.

$y = q(x)$

Sketch graphs of the following functions on the axes provided:

(a)

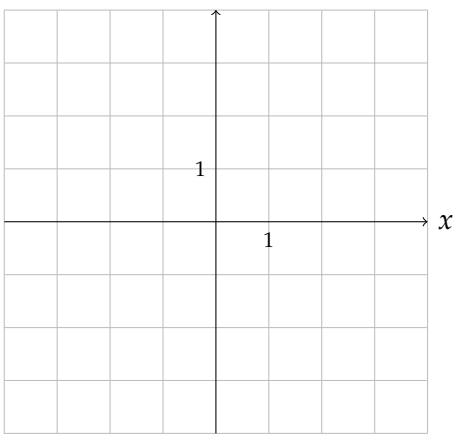

$y = q(x+1)$

(b)

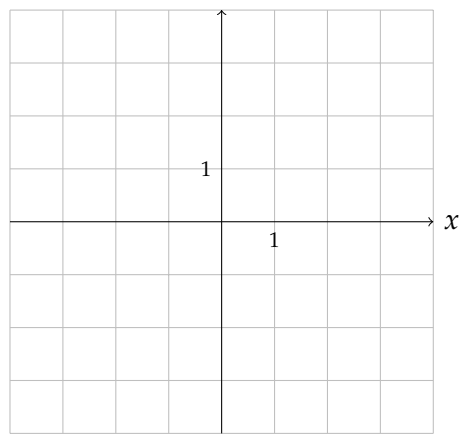

$y = -2q(x+1)$